NAME: _____

1.

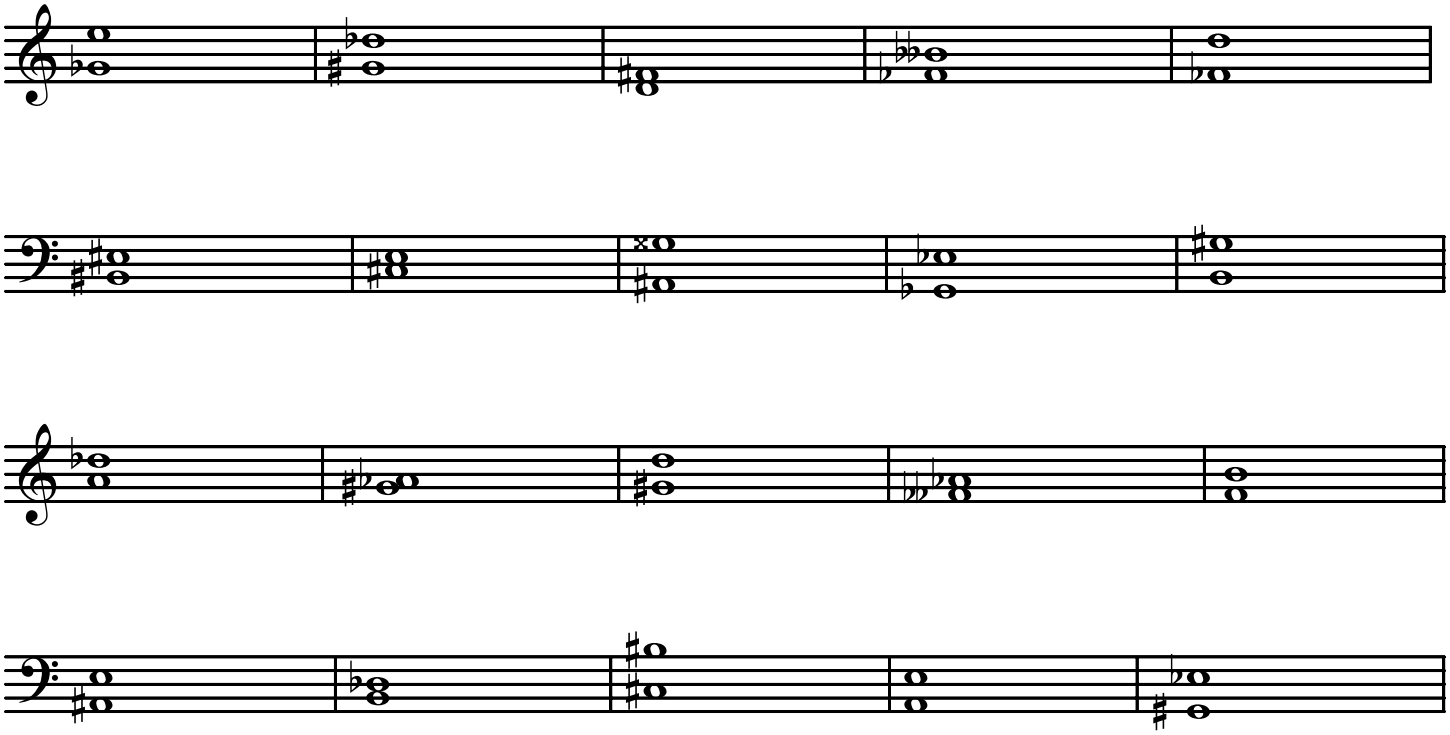

Identify the following intervals by numerical size and quality.

2.

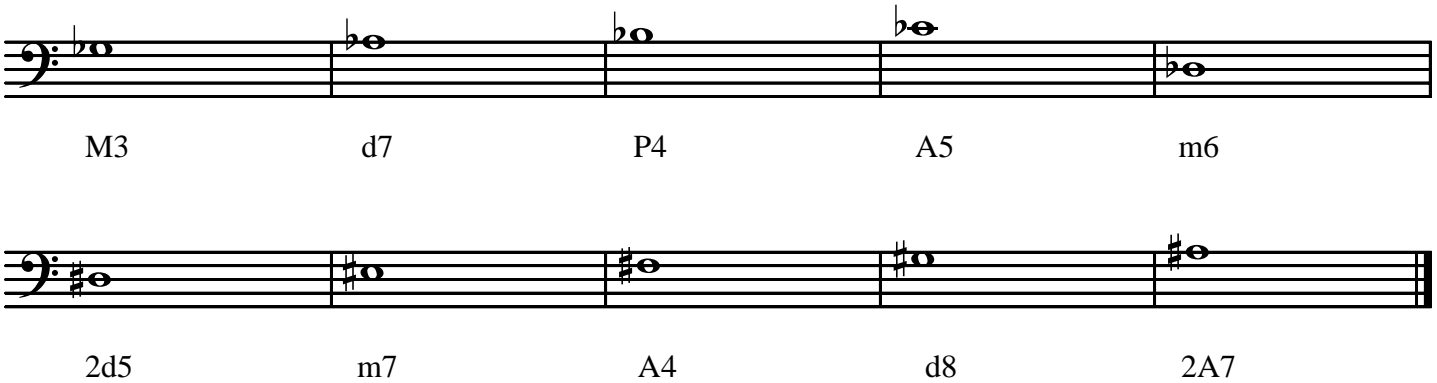

Supply the intervals asked for **below** the given notes.

M3 d7 P4 A5 m6

2d5 m7 A4 d8 2A7