NAME: _____

1.

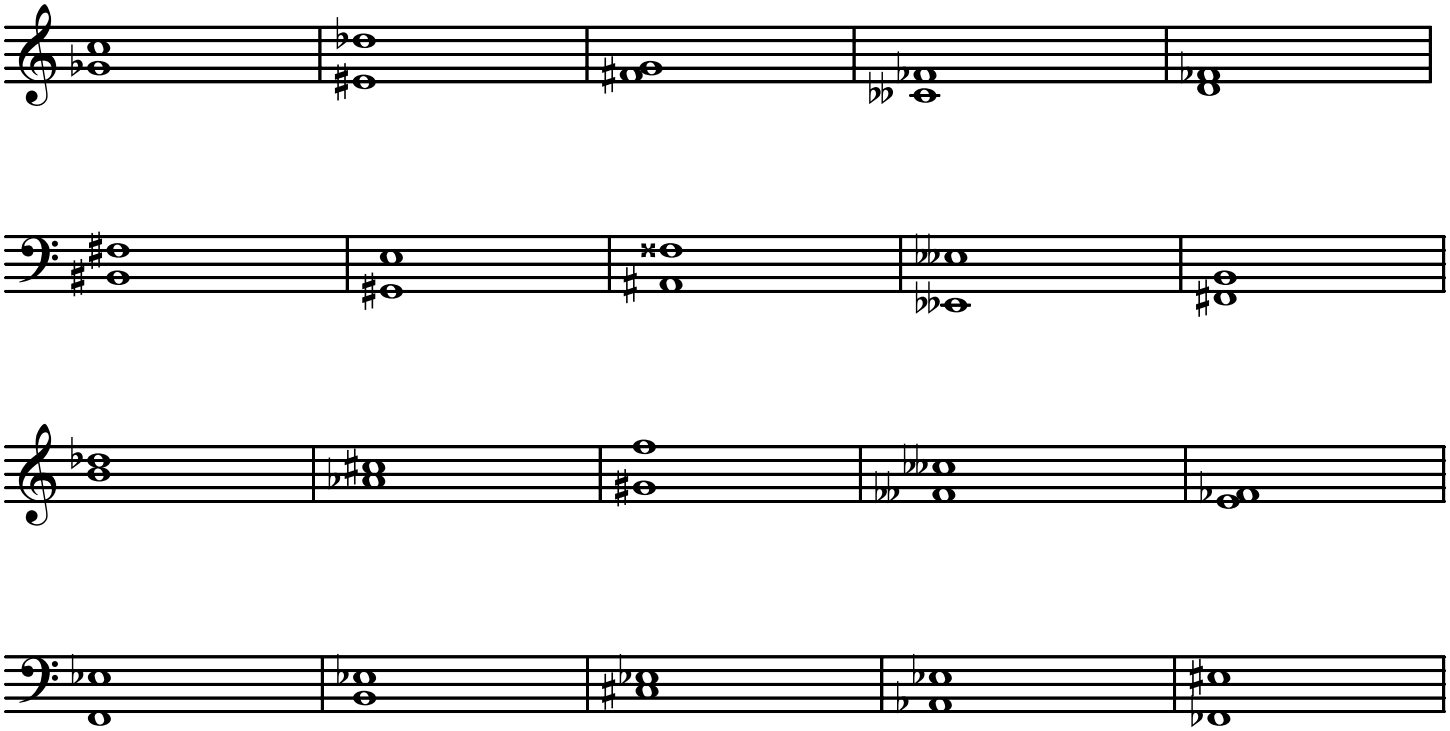

Identify the following intervals by numerical size and quality.

2. Supply the intervals asked for **above** the given notes.

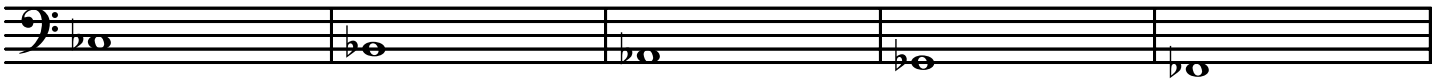

M3 d7 P4 A5 m6

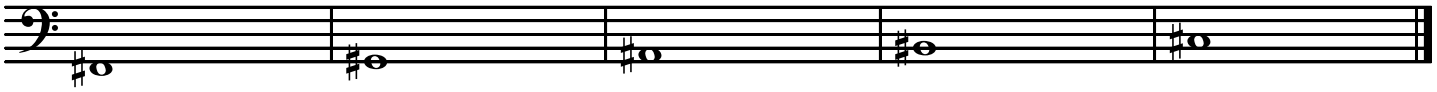

2d5 m7 A4 d8 2A7